5 PUZZEL

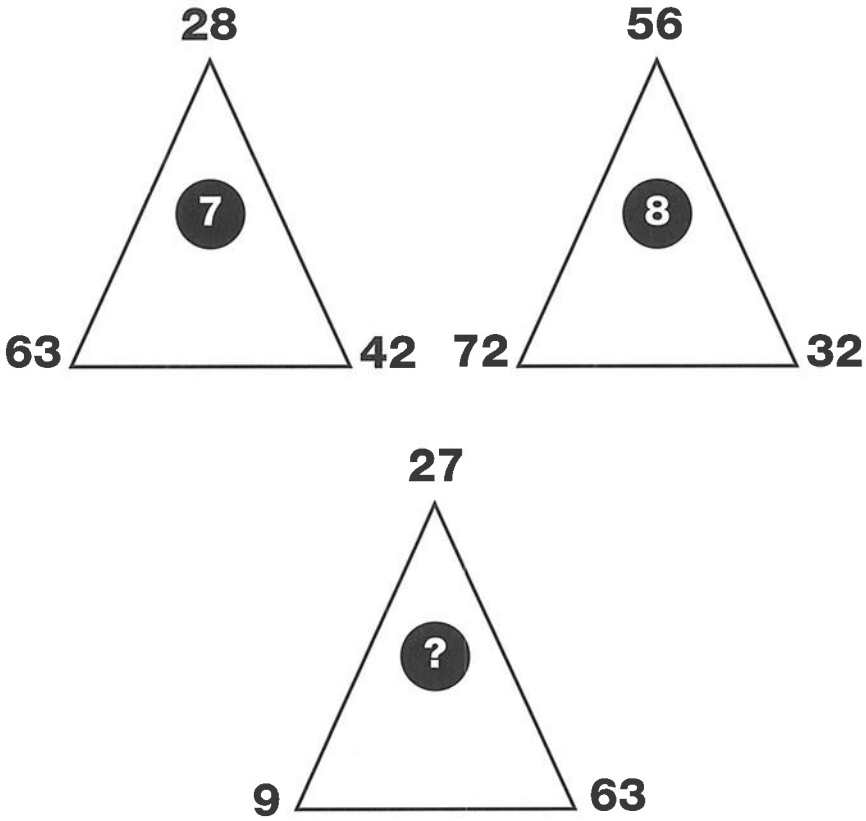

Welk getal ontbreekt in de laatste driehoek?

6 PUZZEL

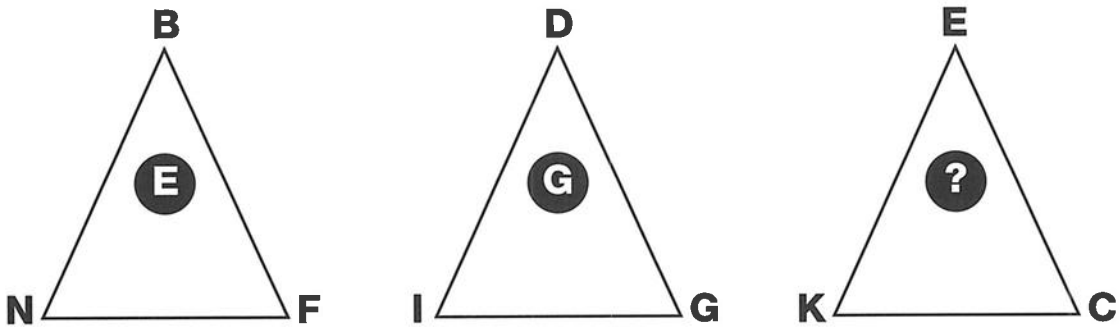

Wat moet logischerwijs op de plaats van het vraagteken komen?

7 PUZZEL

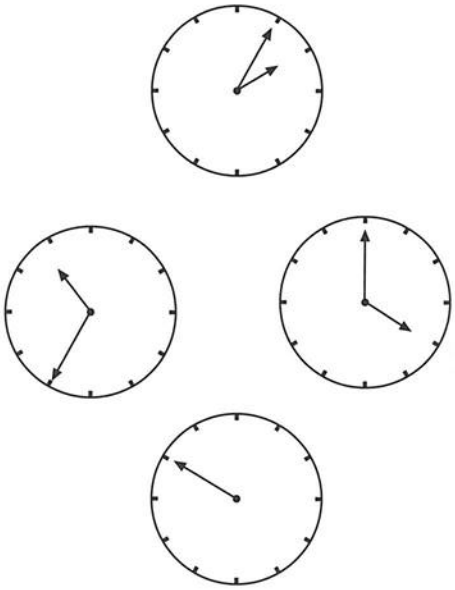

Waar wijst de ontbrekende wijzer naartoe?

8 PUZZEL

Welke letter maakt de puzzel compleet?

B	D	G
K	M	P
T	V	?

9 PUZZEL

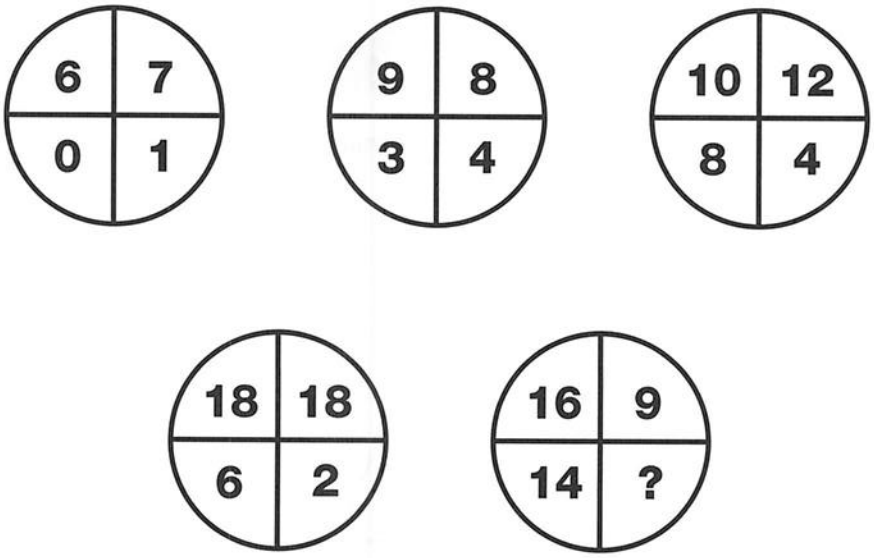

Welk getal ontbreekt?

10 PUZZEL

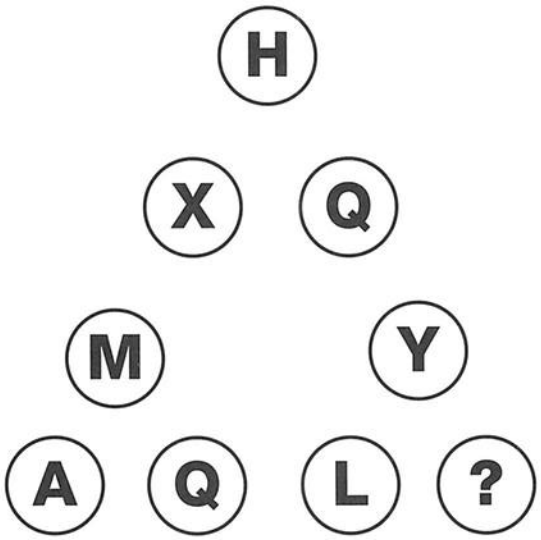

Welke letter maakt de puzzel compleet?

11 PUZZEL

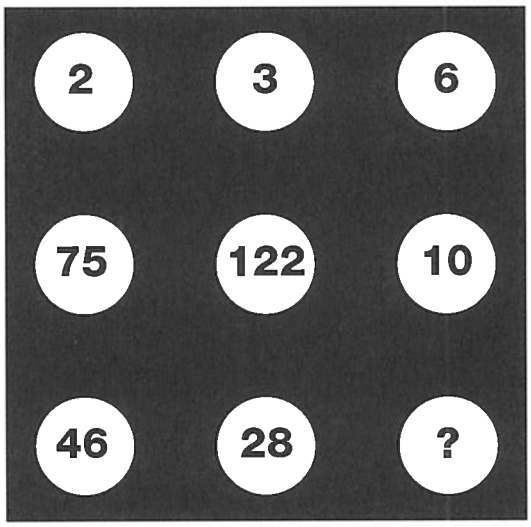

Welk getal ontbreekt?

12 PUZZEL

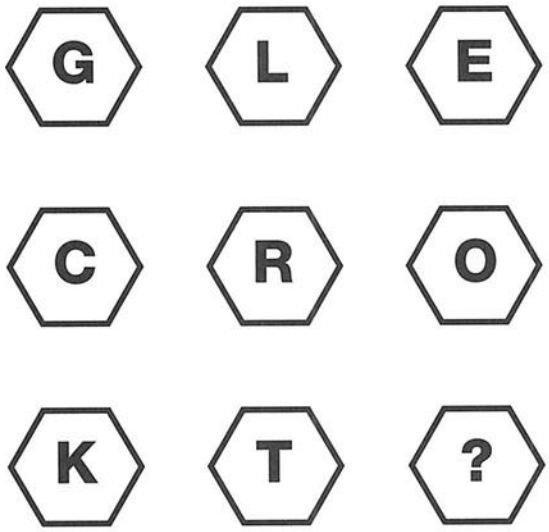

Wat moet hier op de plaats van het vraagteken komen?

13 PUZZEL

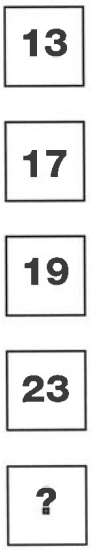

Wat moet logischerwijs op de plaats van het vraagteken komen?

14 PUZZEL

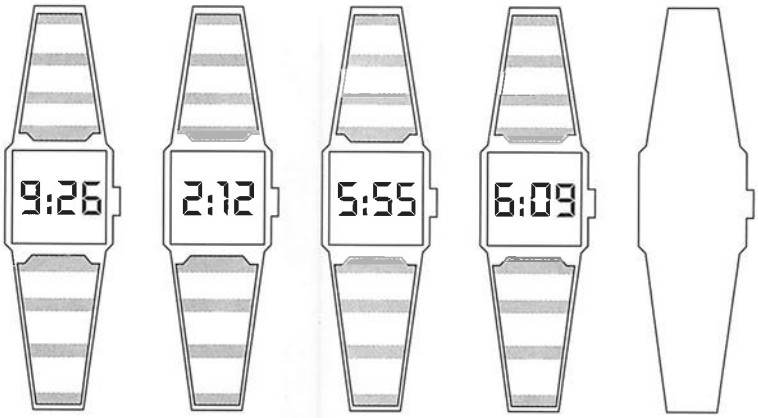

Welk van de horloges A–E moet in de lege ruimte komen?

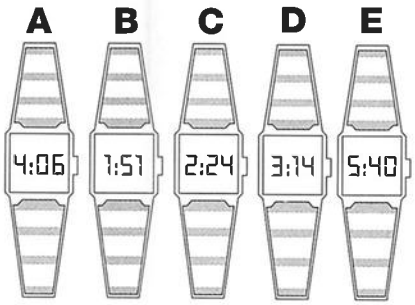

15 PUZZEL

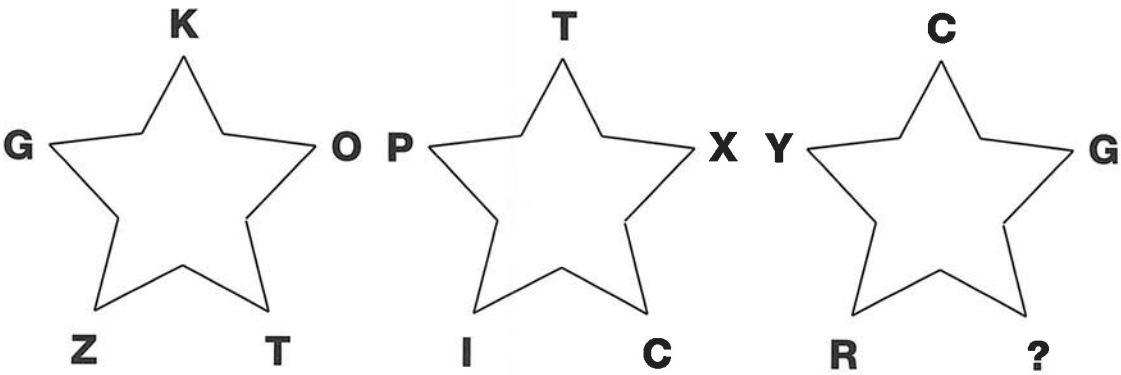

Wat ontbreekt hier?

16 PUZZEL

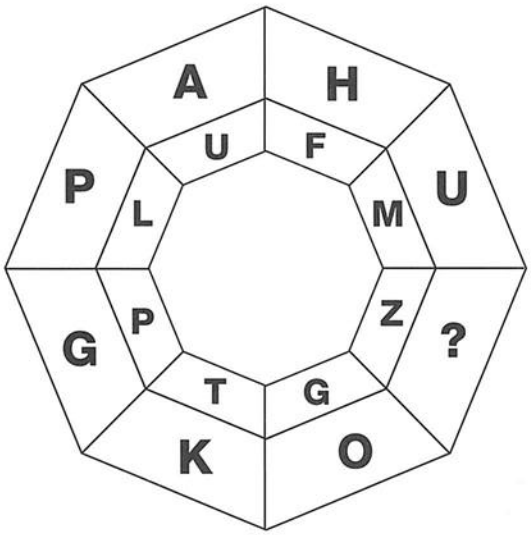

Wat moet hier op de plaats van het vraagteken komen?

17 PUZZEL

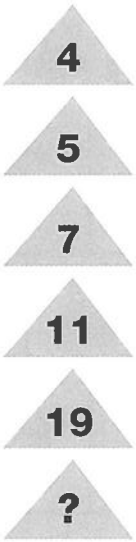

Welk getal ontbreekt aan het einde van deze reeks?

18 PUZZEL

Welk getal ontbreekt?

3	1	4	2	7	5
4	3	2	3	2	6
6	3	5	4	8	10
9	5	6	6	9	15
14	7	10	9	16	24
22	11	15	14	24	?

19 PUZZEL

Wat maakt de puzzel compleet?

8	12	9
10	7	20
3	10	?

20 PUZZEL

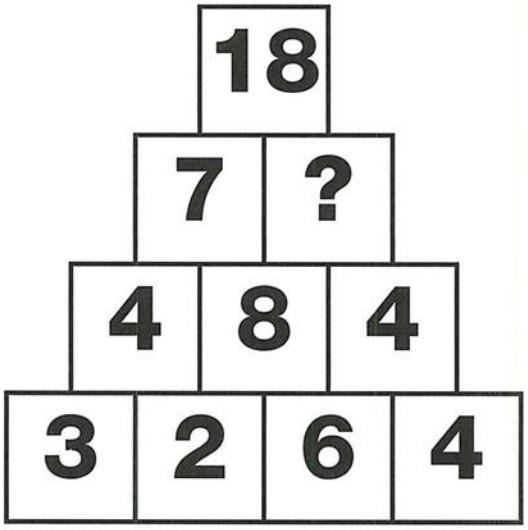

Wat ontbreekt in deze piramide?

21 PUZZEL

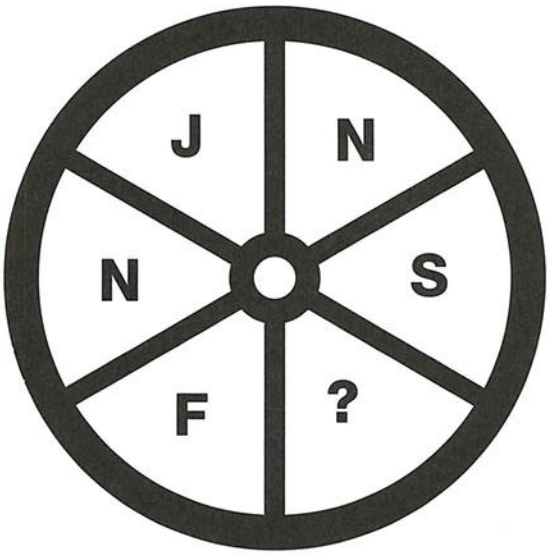

Welke letter ontbreekt in dit rad?

22 PUZZEL

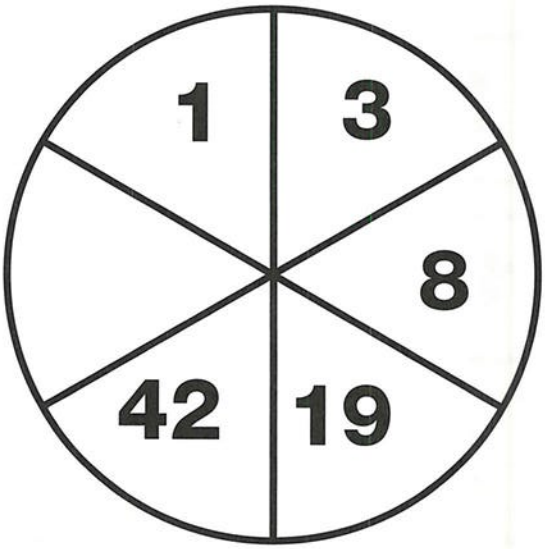

Wat ontbreekt in het lege segment?

23 PUZZEL

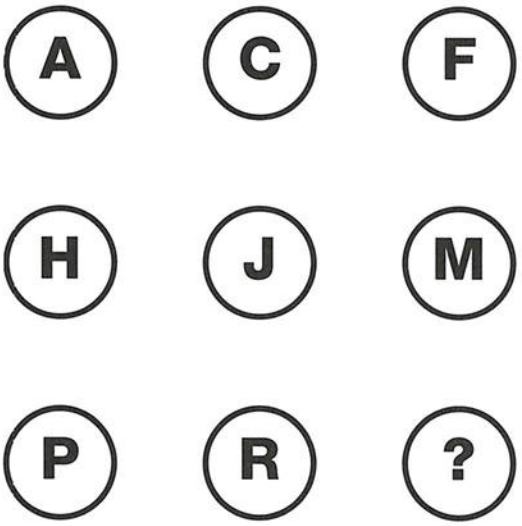

Wat maakt de puzzel compleet?

24 PUZZEL

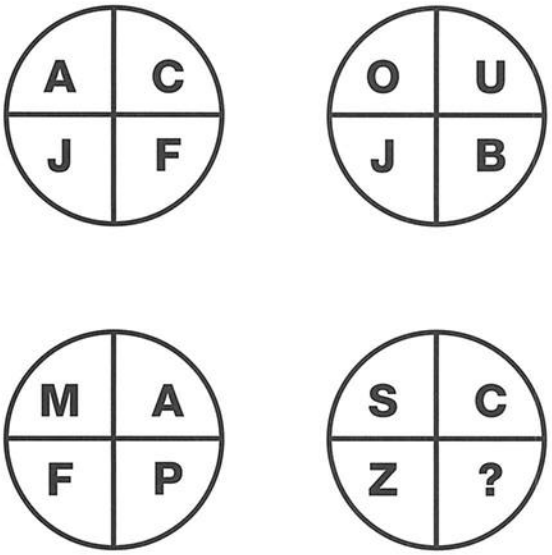

Wat moet logischerwijs op de plaats van het vraagteken komen?

25 PUZZEL

Welke drie letters ontbreken hier?

A	F	K	P	U	Z	E
L	S	Z	G	N	U	J
G	T	C	L	U	B	O
B	M	N		D	I	T
W	F	E	V	?	P	Y
R	Y	R	K	D	?	D
M	H	C	X	S	N	?

26 PUZZEL

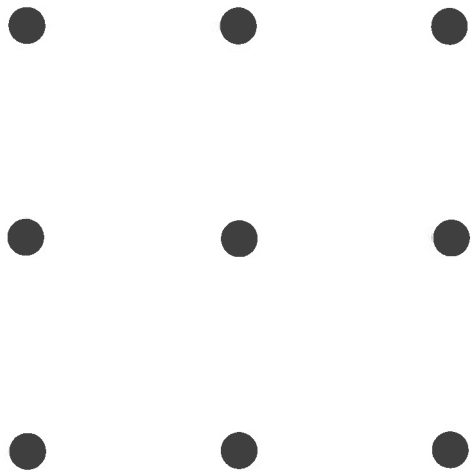

Kunt u zonder uw pen van het papier te halen 4 rechte lijnen trekken die midden door onderstaande stippen lopen?

27 PUZZEL

Kunt u de getallen in de lege vierkanten aanvullen zodat de som van de getallen op elke horizontale, verticale en diagonale lijn 33 is?

9		13
	21	

28 PUZZEL

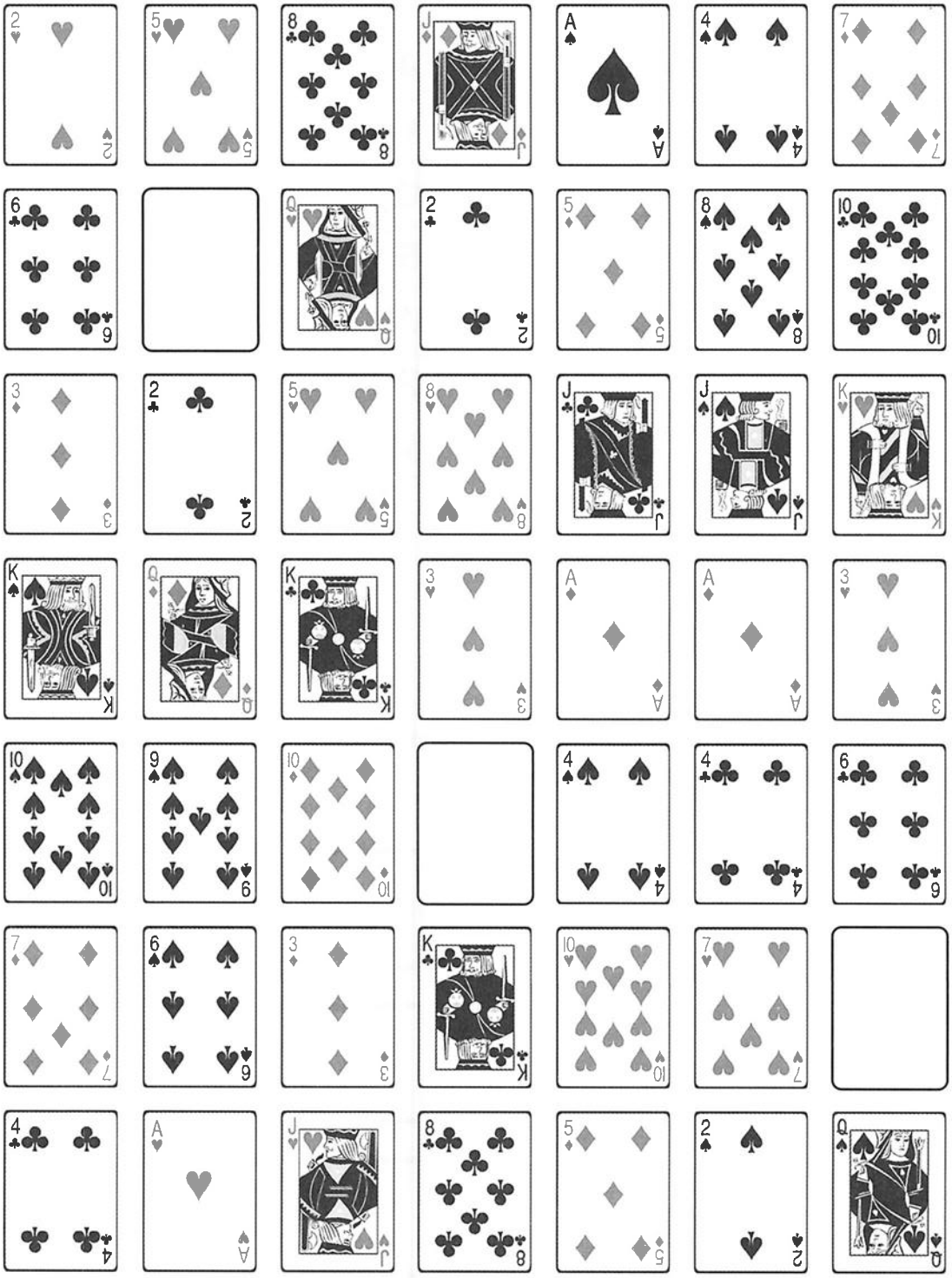

Welke speelkaarten ontbreken hier?

1 PUZZEL

Welk getal ontbreekt?

10	3	4
6	6	1
5	8	?

2 PUZZEL

Wat moet logischerwijs op de plaats van het vraagteken komen?

G

N K

I P

E U P ?

3 PUZZEL

Welk getal maakt de puzzel compleet?

4	1	11
3	5	21
2	4	?

4 PUZZEL

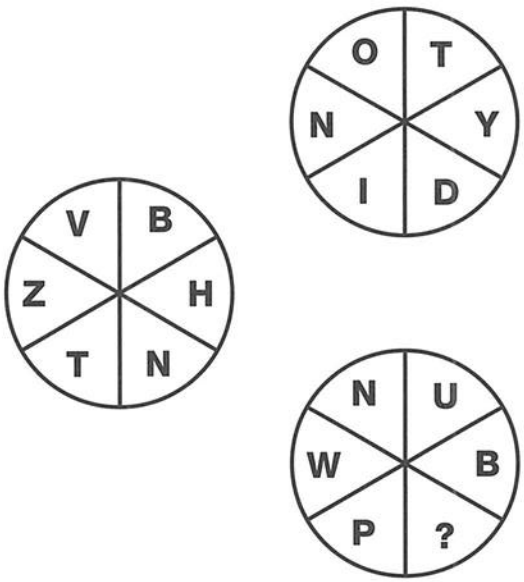

Welke letter maakt de puzzel compleet?

5 PUZZEL

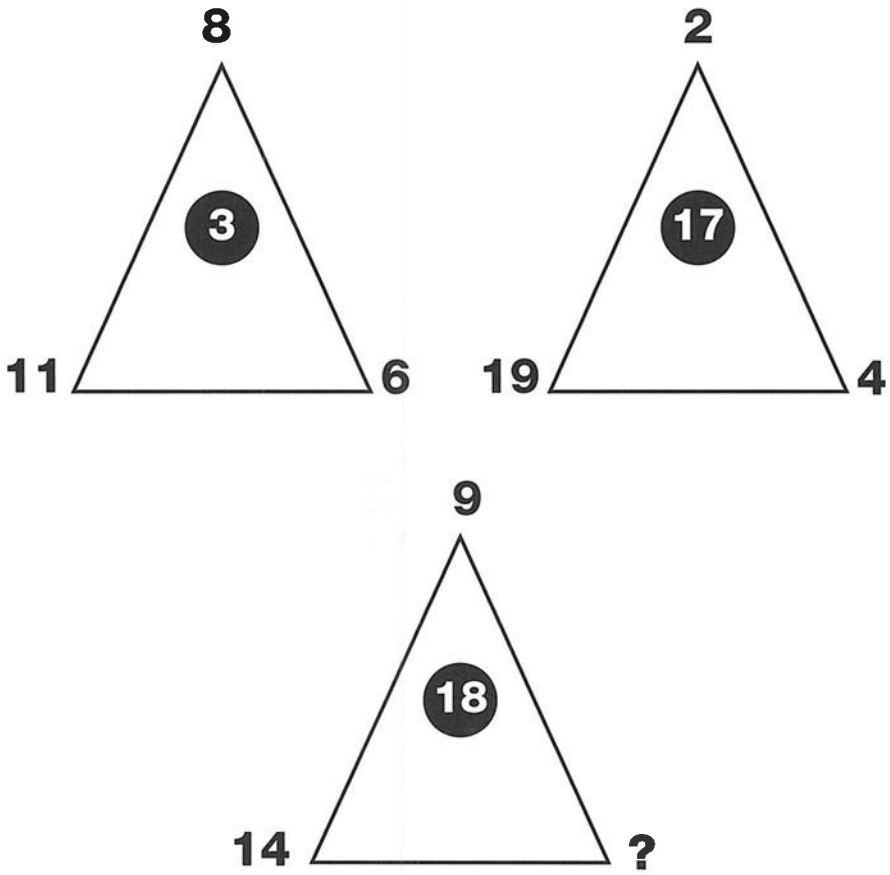

Welk getal ontbreekt bij de onderste driehoek?

6 PUZZEL

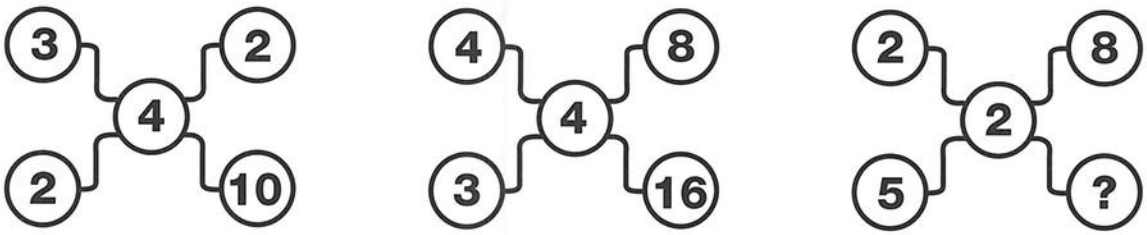

Welk getal maakt de puzzel compleet?

7 PUZZEL

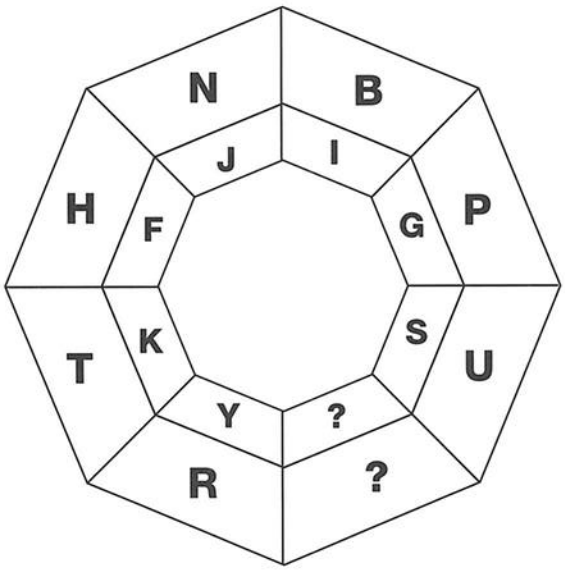

Welke twee letters maken deze puzzel compleet?

8 PUZZEL

Wat moet logischerwijs op de plaats van het vraagteken komen?

11	6	7
2	3	8
13	9	?

9 PUZZEL

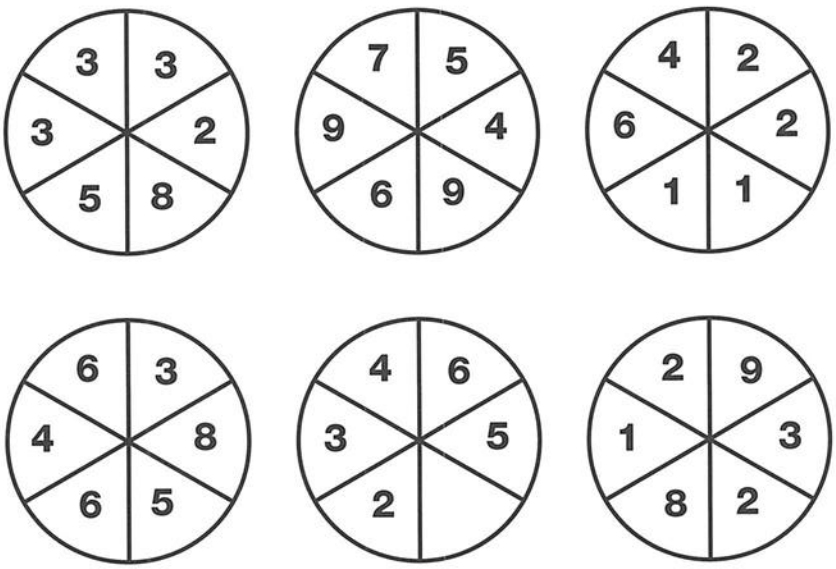

Welk cijfer ontbreekt hier?

10 PUZZEL

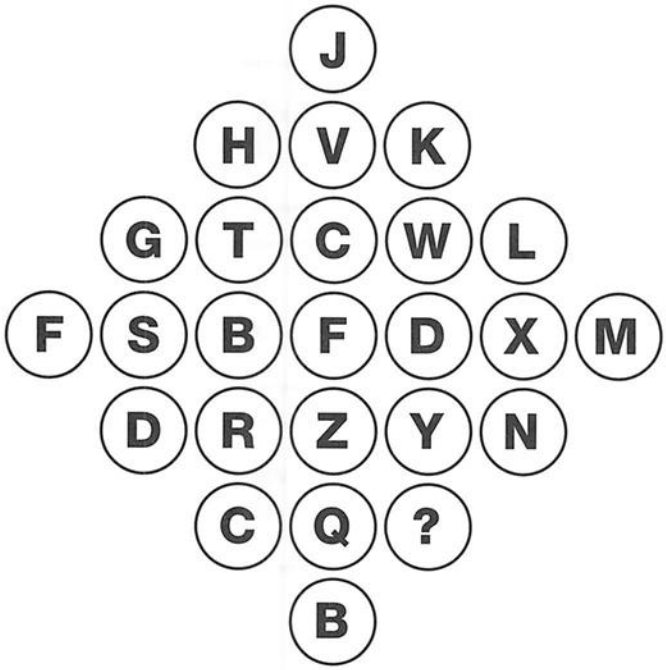

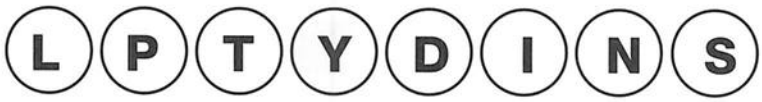

Welke letter ontbreekt op de laatste rij van deze ruit?

11 PUZZEL

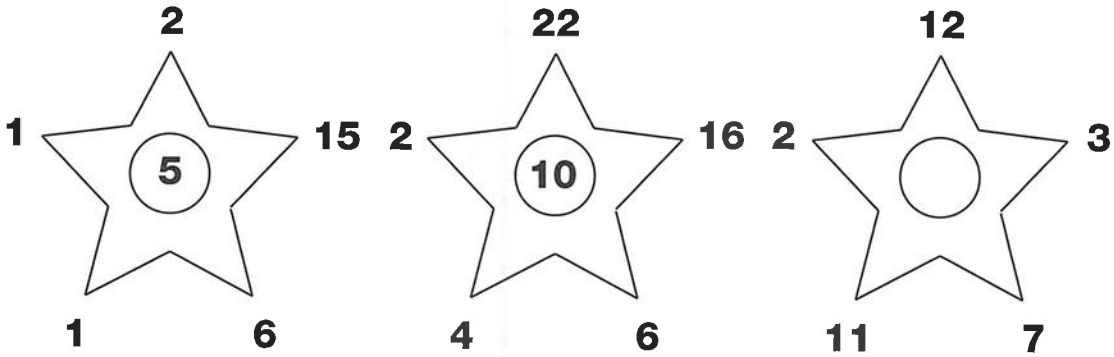

Welk getal maakt de puzzel compleet?

12 PUZZEL

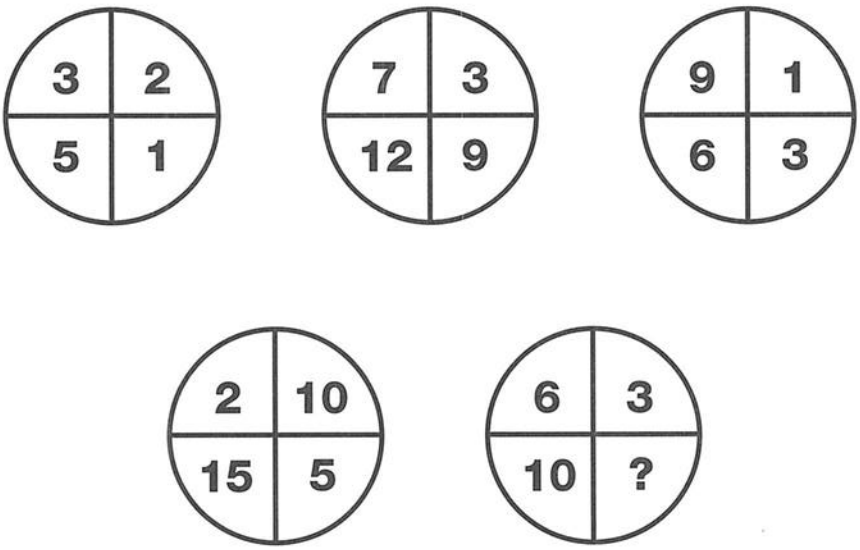

Wat moet logischerwijs op de plaats van het vraagteken komen?

13 PUZZEL

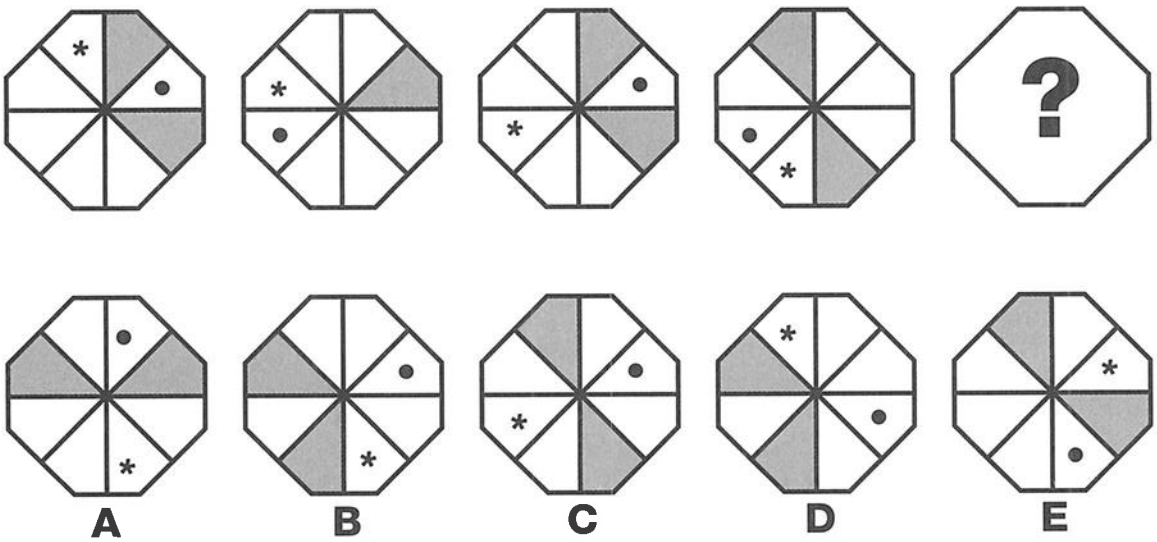

Welk patroon maakt deze reeks compleet?

14 PUZZEL

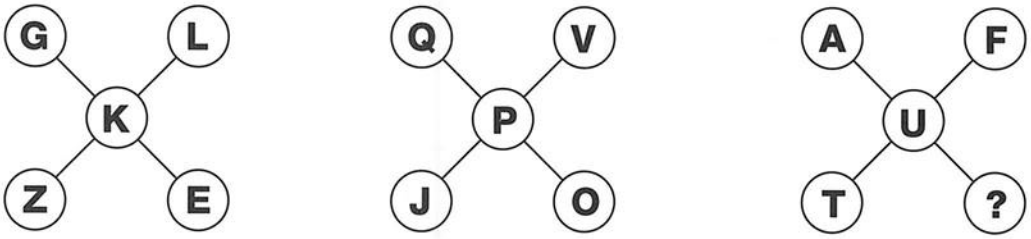

Welke letter maakt de puzzel compleet?

15 PUZZEL

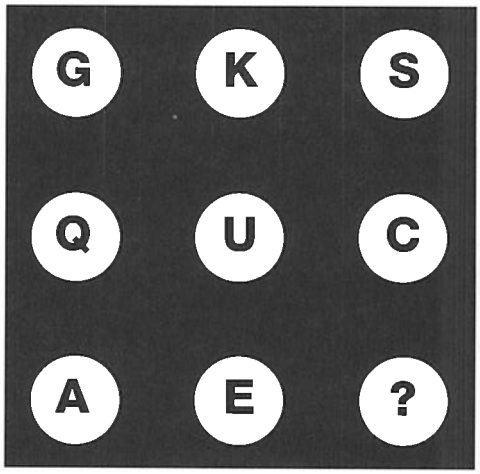

Welke letter ontbreekt hier op de plaats van het vraagteken?

16 PUZZEL

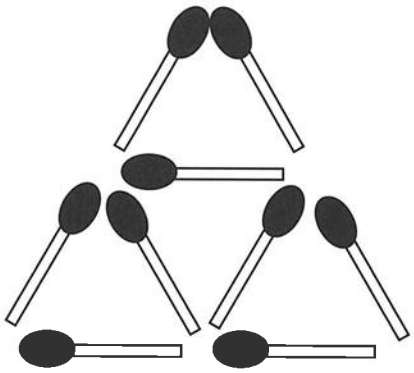

Deze 9 lucifers vormen 5 gelijkzijdige driehoeken. Kunt u met slechts 6 lucifers 4 gelijkzijdige driehoeken maken?

17 PUZZEL

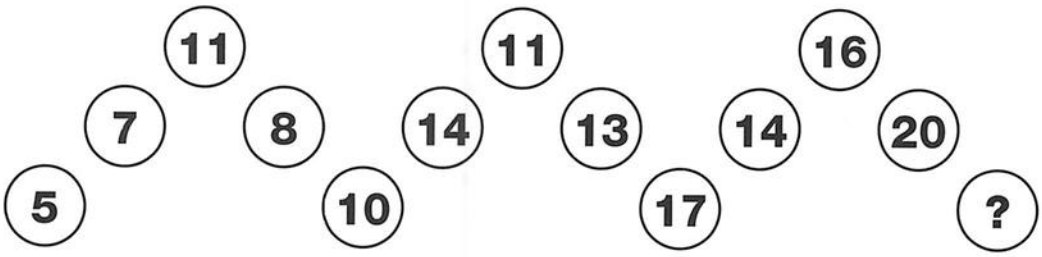

Welk getal maakt de puzzel compleet?

18 PUZZEL

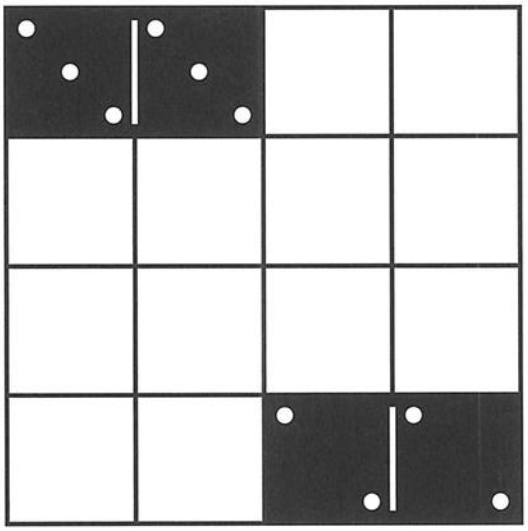

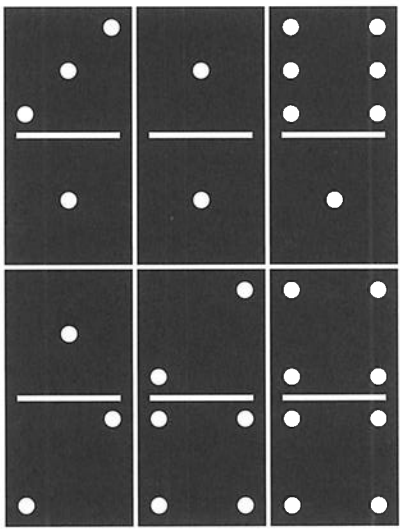

Kunt u de dominostenen zo aan elkaar leggen dat de stenen op elke horizontale, verticale en diagonale lijn in totaal 10 ogen hebben?

19 PUZZEL

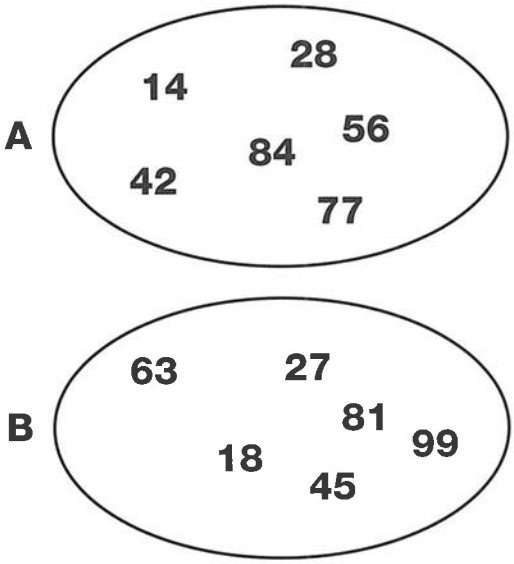

Welk getal hoort niet thuis en ovaal A en welk niet in ovaal B?

20 PUZZEL

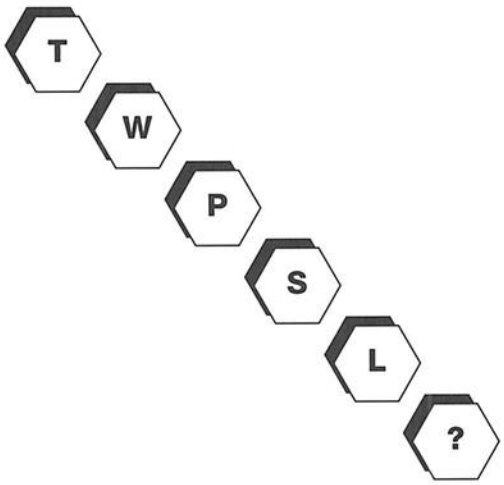

Wat moet logischerwijs op de plaats van het vraagteken komen?

21 PUZZEL

Welke drie cijfers ontbreken hier?

5	3	2	9	1	6	7	7	5
9	2	6	3	7	6	6	4	3
1	6	3	4	8	5	8	9	3
8	2	4	9	7	6	9	2	1
3	7	2	9	5	8	6	4	5
5	6	3	1	9	2	8	7	9
6	8	5	2	3	4	9	8	6
3	9	2	5	7	8	4	7	7
8	?	5	9	9	4	3	6	3
4	3	9	8	6	9	7	2	6
2	7	6	4	?	6	8	8	5
6	1	7	9	8	6	8	5	6
5	9	2	8	6	5	9	?	5
9	6	7	3	8	5	7	4	9

22 PUZZEL

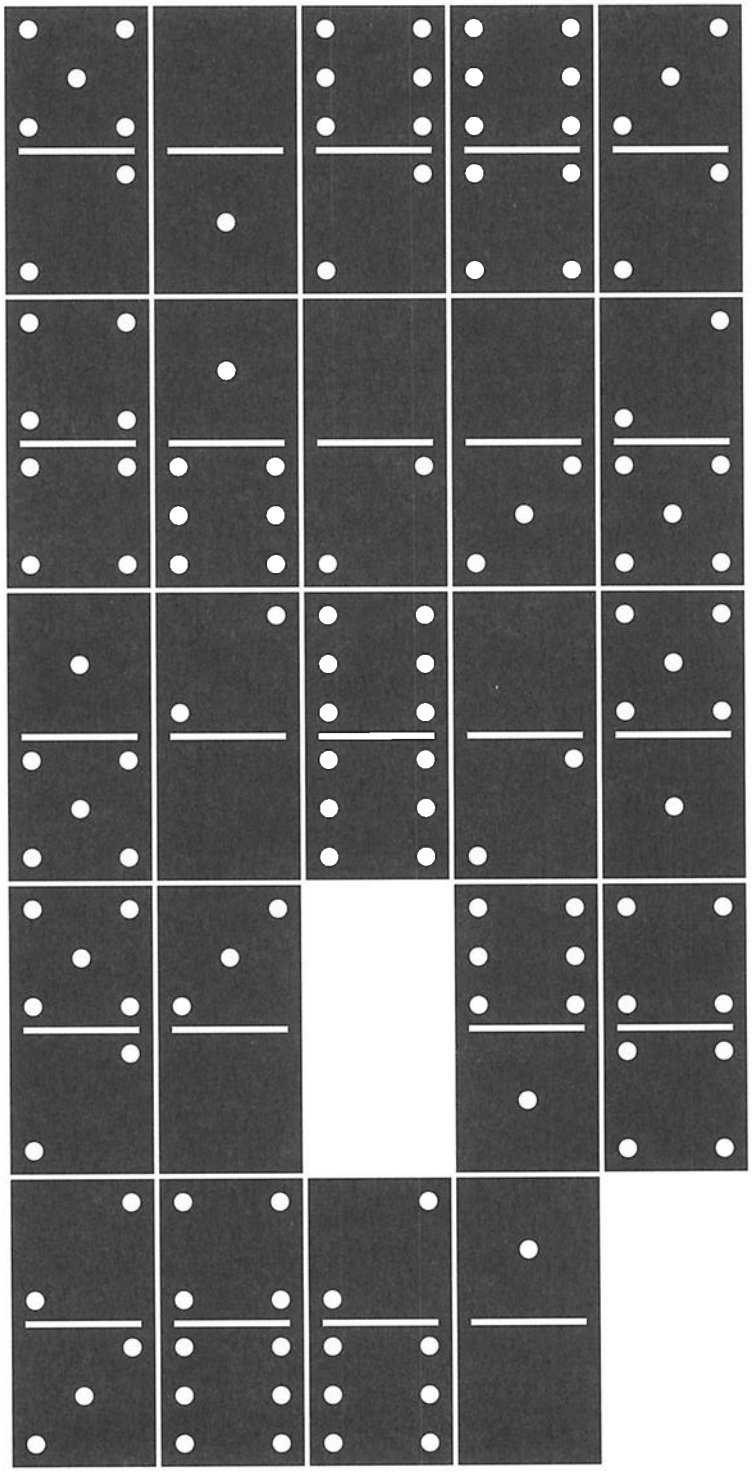

Welke twee dominostenen ontbreken?

1 PUZZEL

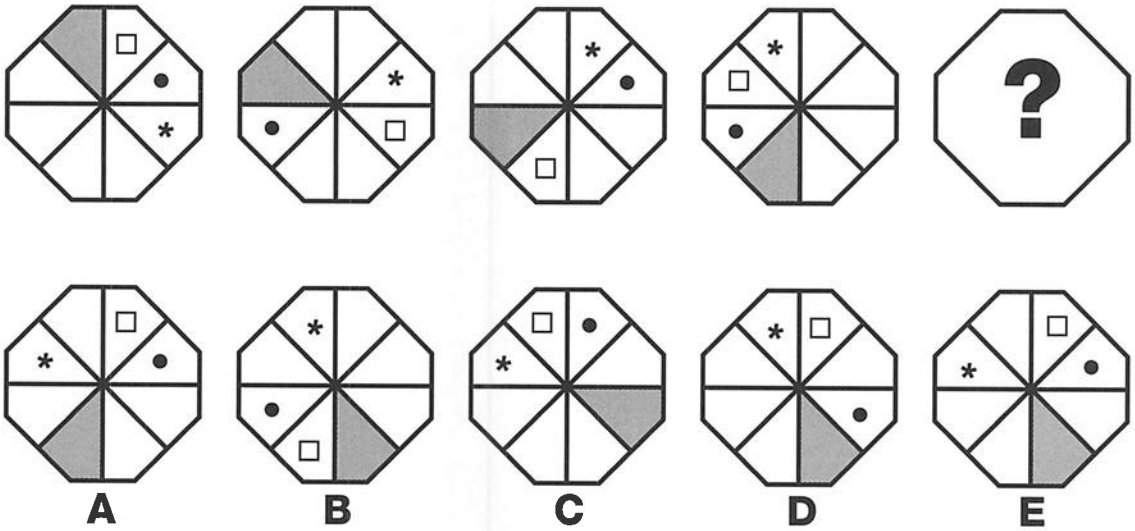

Welk van de patronen A–E maakt de reeks af?

2 PUZZEL

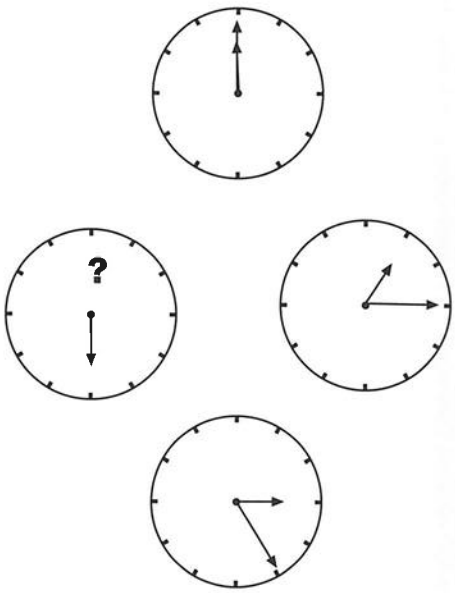

Waar wijst de ontbrekende wijzer naartoe?

3 PUZZEL

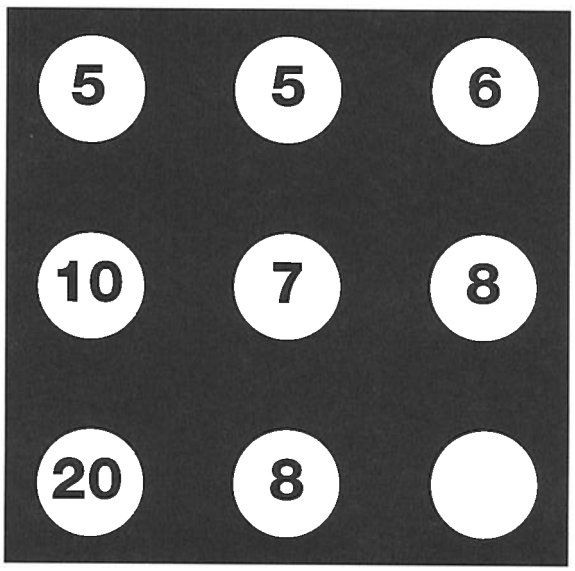

Welk getal ontbreekt?

4 PUZZEL

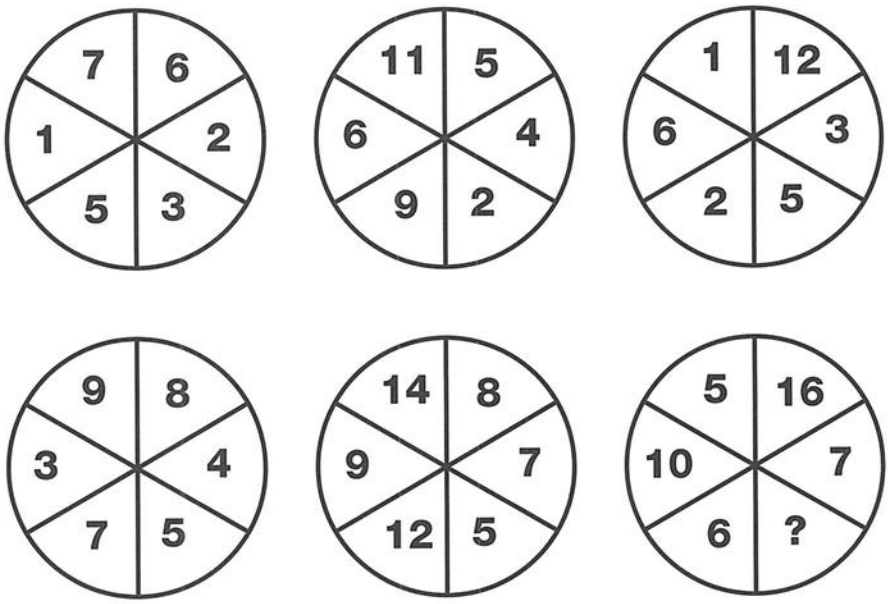

Welk getal maakt de puzzel compleet?

5 PUZZEL

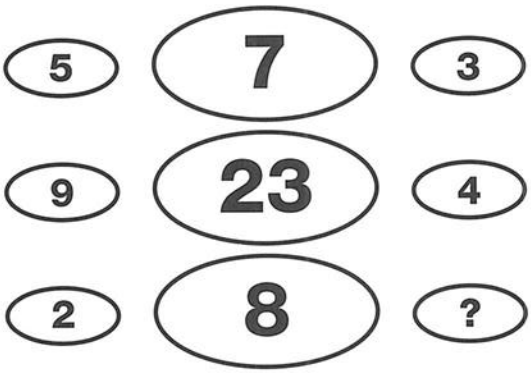

Wat moet logischerwijs op de plaats van het vraagteken komen?

6 PUZZEL

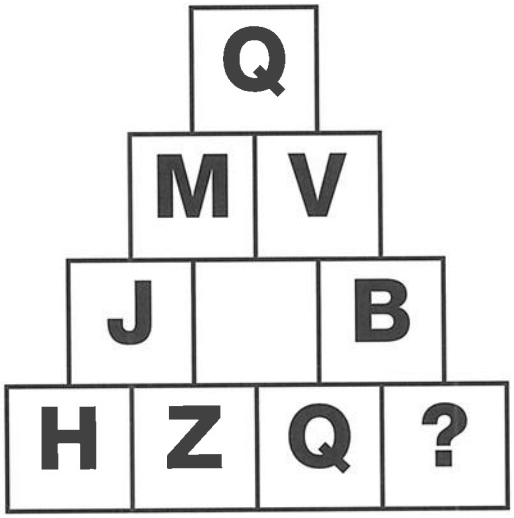

Welke letter ontbreekt in het vakje rechtsonder van deze piramide?

7 PUZZEL

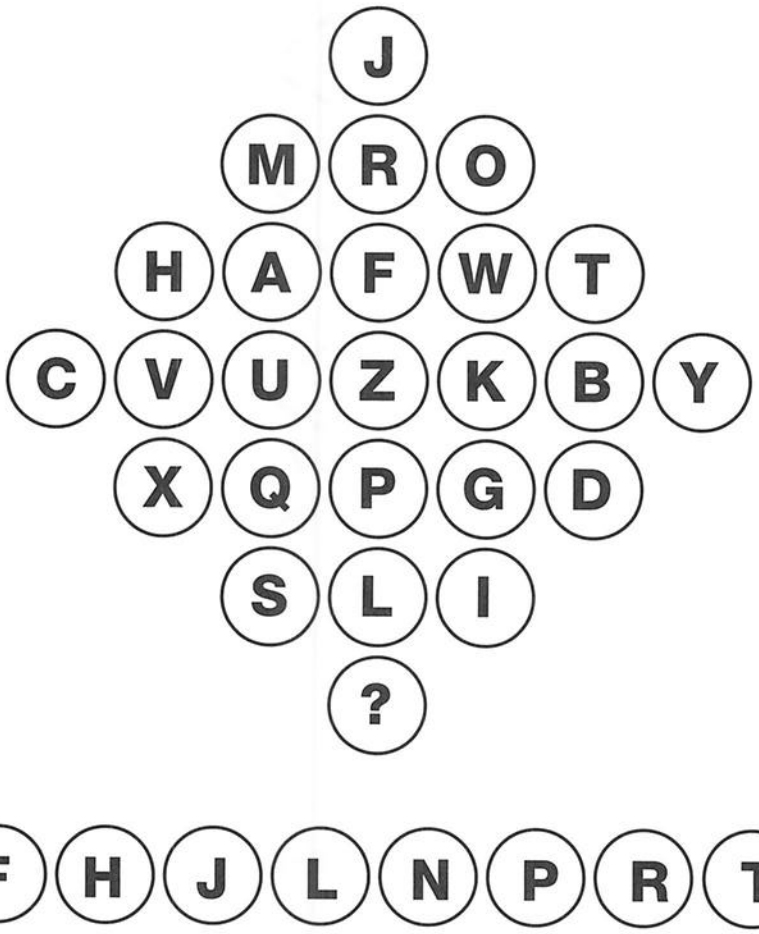

Welke letter ontbreekt op de laatste rij van deze ruit?

8 PUZZEL

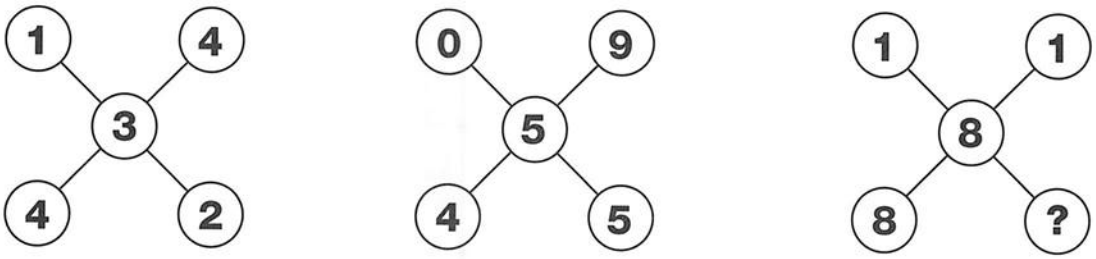

Welk cijfer ontbreekt in de laatste figuur?

9 PUZZEL

Wat moet logischerwijs op de plaats van het vraagteken komen?

125
216
343
512
729
?

10 PUZZEL

Welk getal maakt de puzzel compleet?

5	4	3
7	6	5
14	?	6

11 PUZZEL

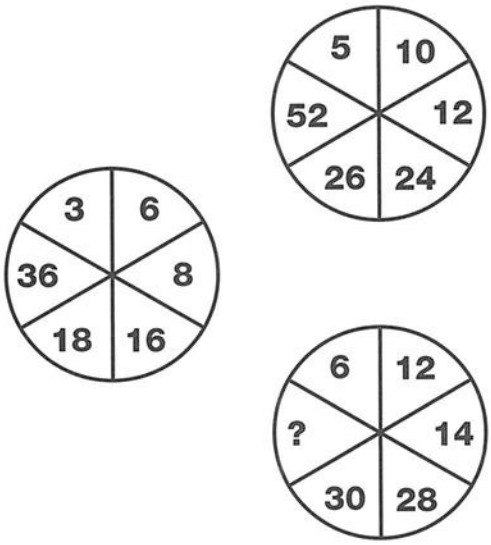

Welk getal ontbreekt?

12 PUZZEL

Welk getal ontbreekt aan deze reeks?

5	3
7	2
11	6
17	9
27	16
43	?

13 PUZZEL

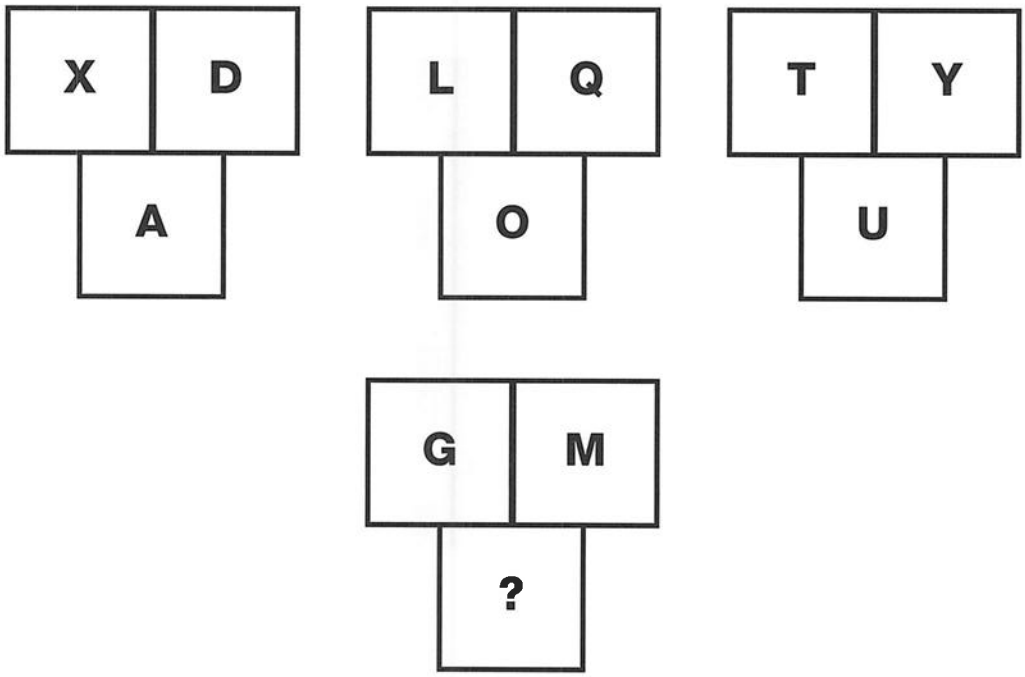

Welke letter maakt de puzzel compleet?

14 PUZZEL

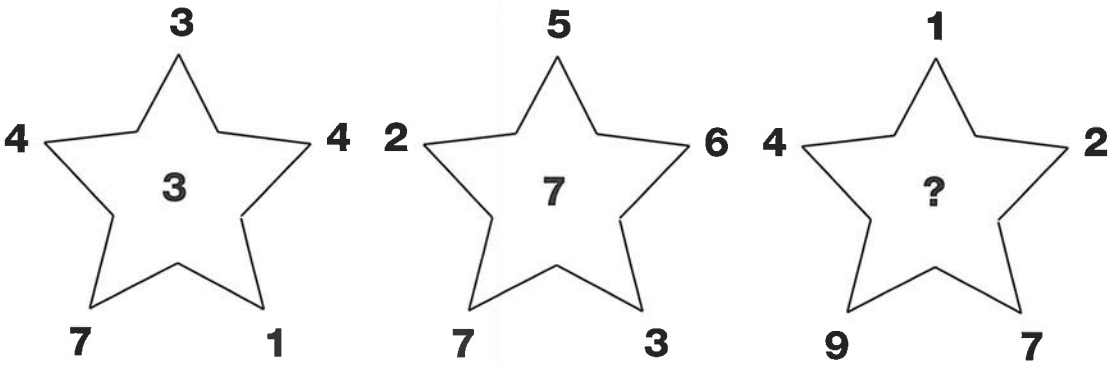

Wat moet logischerwijs op de plaats van het vraagteken komen?

15 PUZZEL

Welke letter moet op de plaats van het vraagteken komen?

B	K	G	A	E	?
G	P	L	F	J	M
K	T	P	J	N	Q
N	W	S	M	Q	T
P	Y	U	O	S	V
Q	Z	V	P	T	W

16 PUZZEL

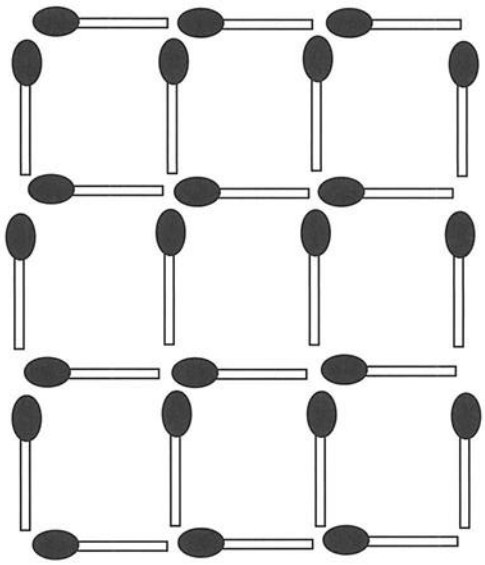

Wat is het minimumaantal lucifers dat u moet verwijderen zodat er slechts 2 vierkanten overblijven?

17 PUZZEL

Welke letter hoort niet thuis in elk van onderstaande ovalen

1 B J P Z F V

2 D N K T Z H

18 PUZZEL

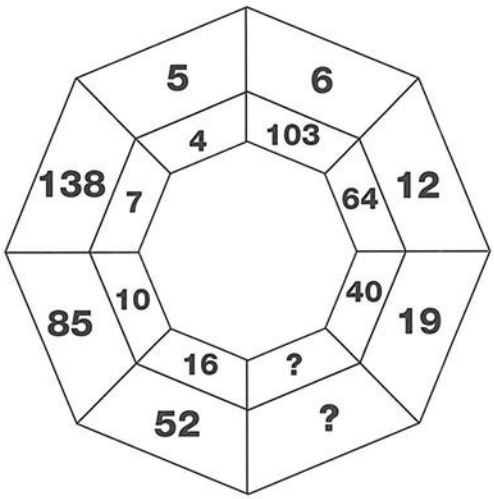

Welke twee getallen ontbreken hier?

19 PUZZEL

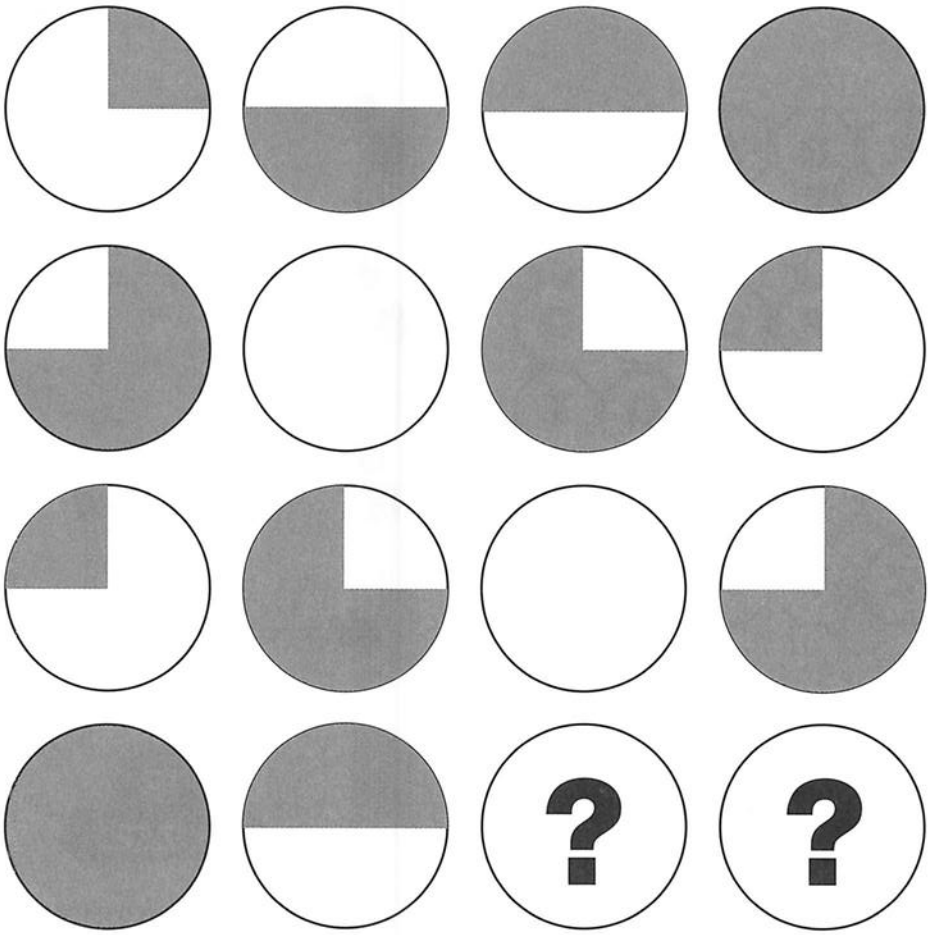

Welke patronen moeten op de plaatsen van de vraagtekens komen?

20 PUZZEL

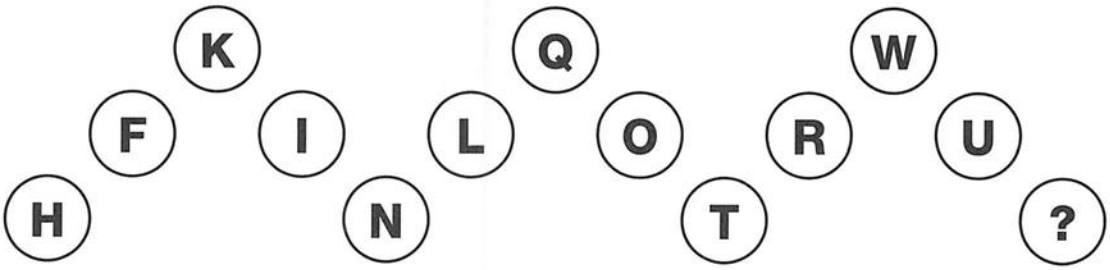

Welke letter ontbreekt?

21 PUZZEL

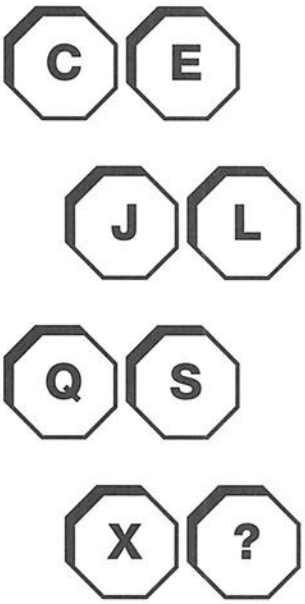

Wat moet logischerwijs op de plaats van het vraagteken komen?

22 PUZZEL

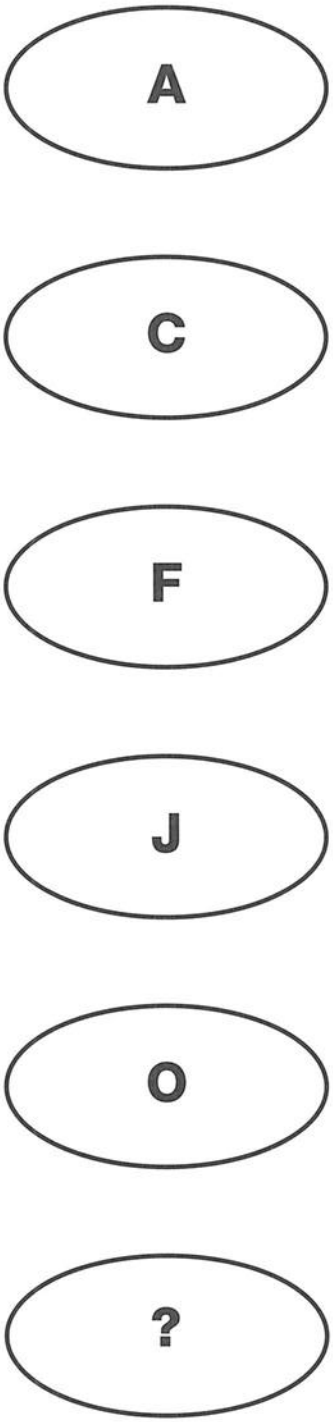

Welke letter maakt de puzzel compleet?

23 PUZZEL

Welke drie letters moeten op de plaatsen van de drie vraagtekens komen?

B	W	R	M	H	C
D	Y	T	O	J	?
G	B	W	R	M	H
K	F	A	V	Q	?
P	K	F	A	V	Q
V	Q	L	G	B	?

24 PUZZEL

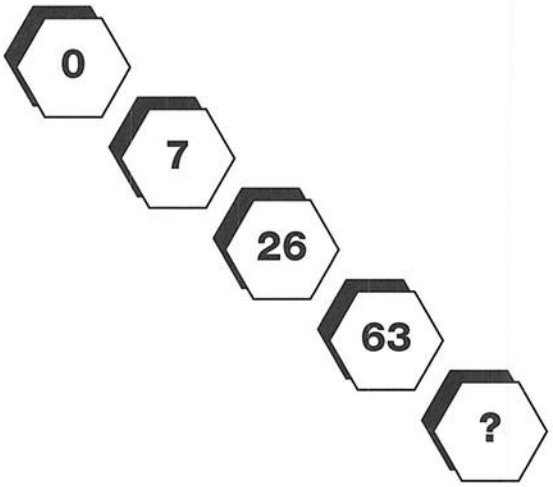

Wat moet logischerwijs op de plaats van het vraagteken komen?

25 PUZZEL

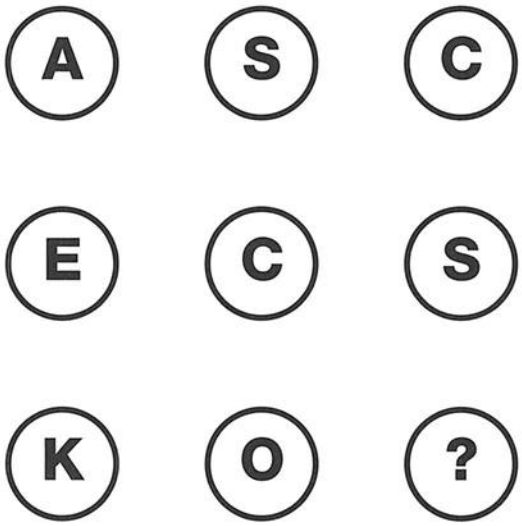

Welke letter maakt de puzzel compleet?

26 PUZZEL

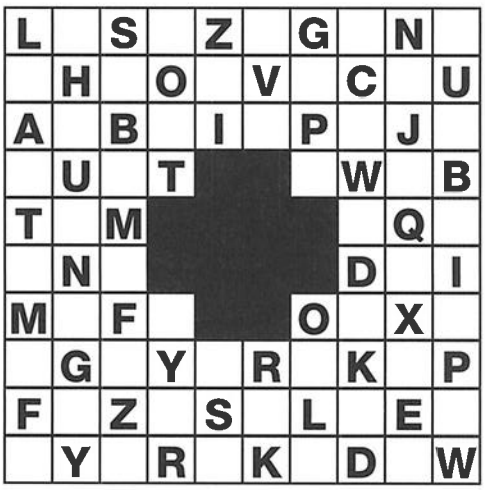

Welk puzzelstuk hoort op de plaats van het zwarte kruis?

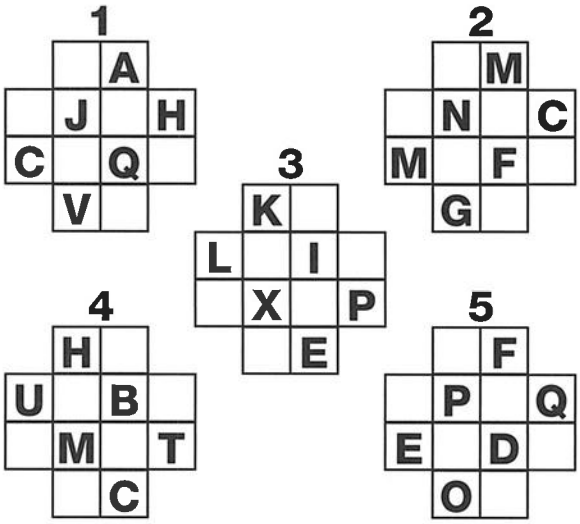

1 PUZZEL

Welke letterreeks maakt deze puzzel compleet?

J	J	P	P	V	V	B	B	H
P	D	V	J	B	P	H	V	N
V	X	B	D	H	J	N	P	T
B	R	H	X	N	D	T	J	Z
H	L	N	R	T	X	?	?	?
N	F	T	L	Z	R	?	?	?
T	Z	Z	F	F	L	?	?	?

2 PUZZEL

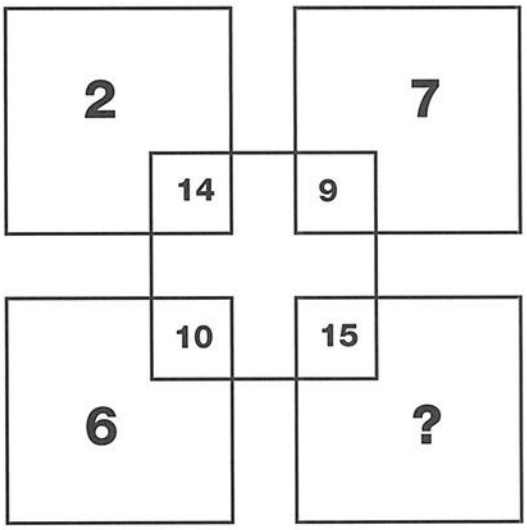

Welk getal maakt de puzzel compleet?

3 PUZZEL

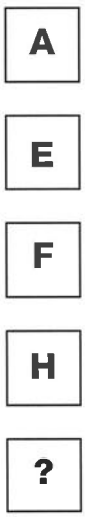

Wat moet logischerwijs op de plaats van het vraagteken komen?

4 PUZZEL

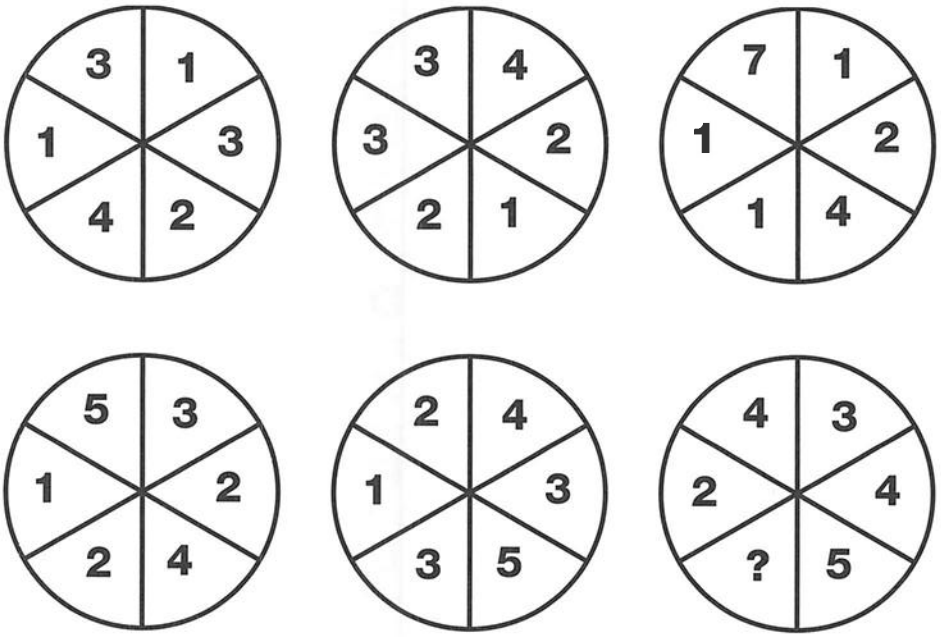

Welke cijfer ontbreekt?

5 PUZZEL

Welk getal maakt de puzzel compleet?

3	6	6
4	7	9
1	4	?

6 PUZZEL

Wat moet logischerwijs op de plaats van het vraagteken komen?

3	2
7	7
11	12
17	15
19	22
27	?

7 PUZZEL

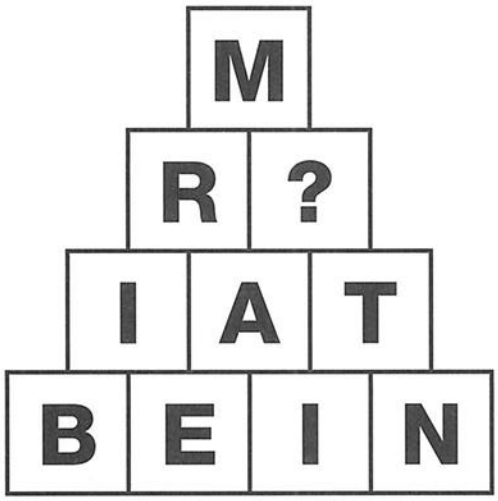

Welke letter ontbreekt in deze piramide?

8 PUZZEL

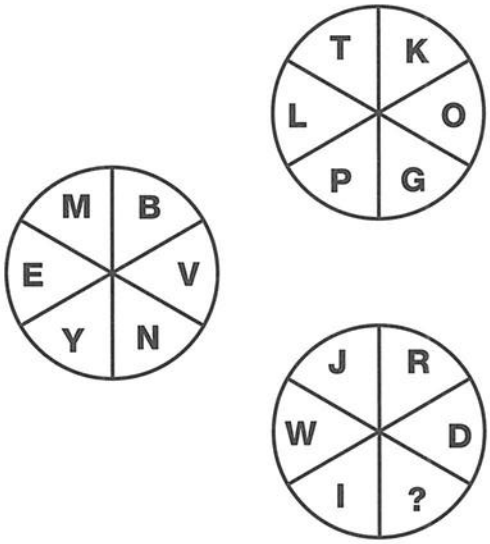

Welke letter maakt de puzzel compleet?

9 PUZZEL

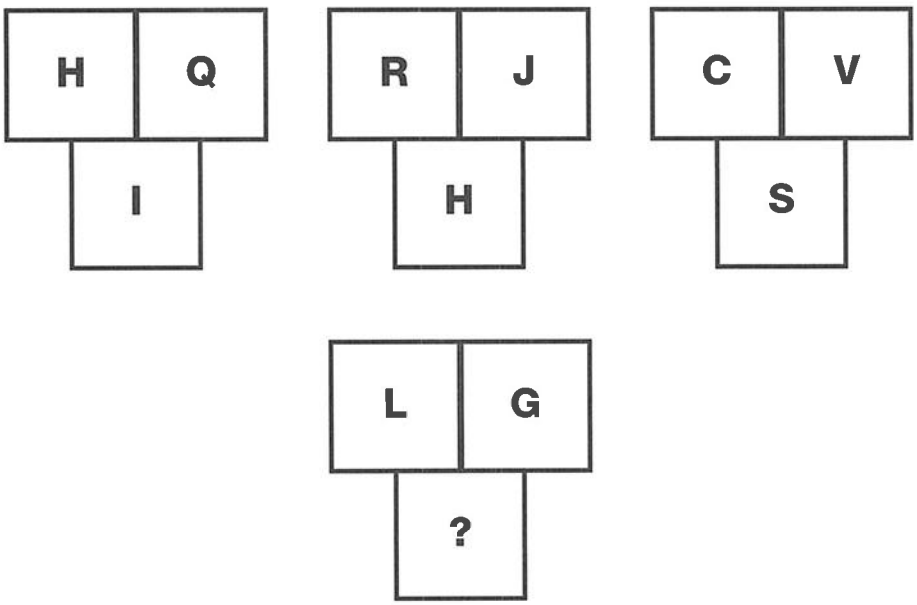

Welke letter moet logischerwijs op de plaats van het vraagteken komen?

10 PUZZEL

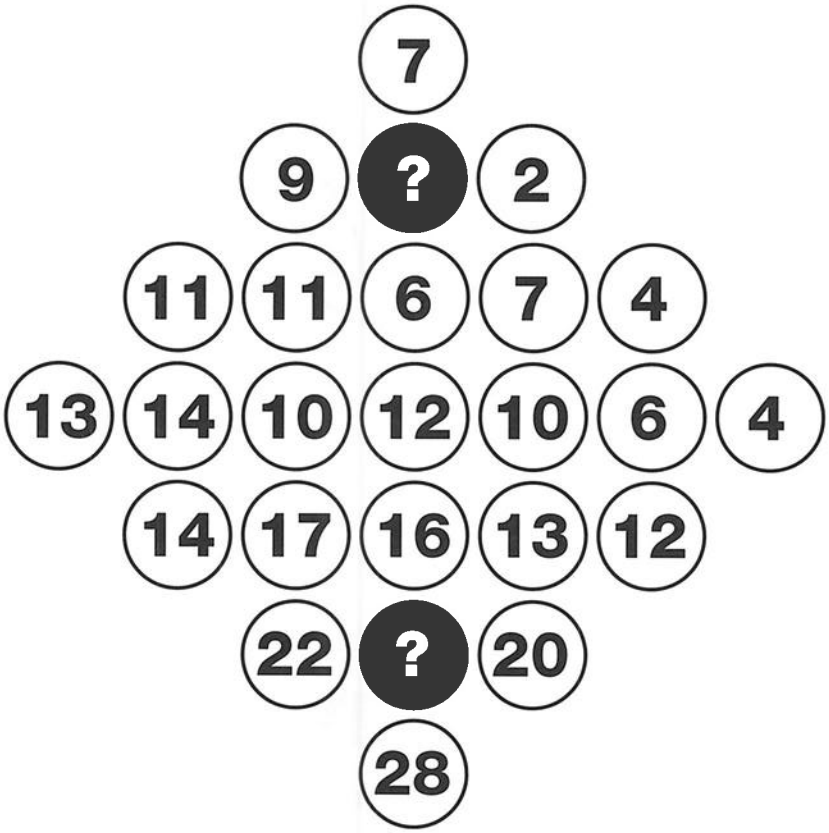

Welke getallen ontbreken hier?

11 PUZZEL

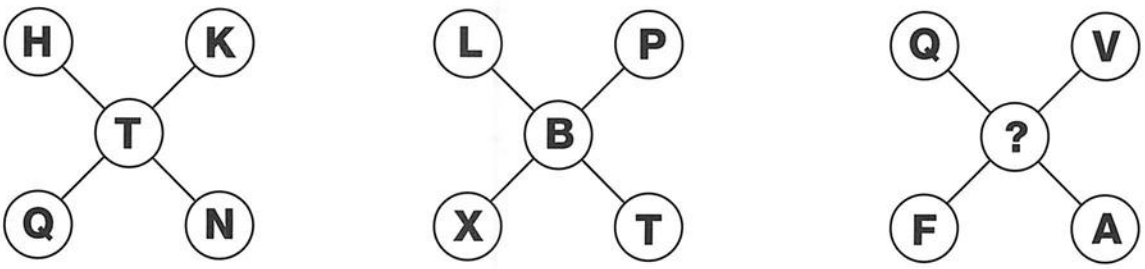

Welke letter moet hier op de plaats van het vraagteken komen?